Levees and Floodplains

What is this? How has it formed?

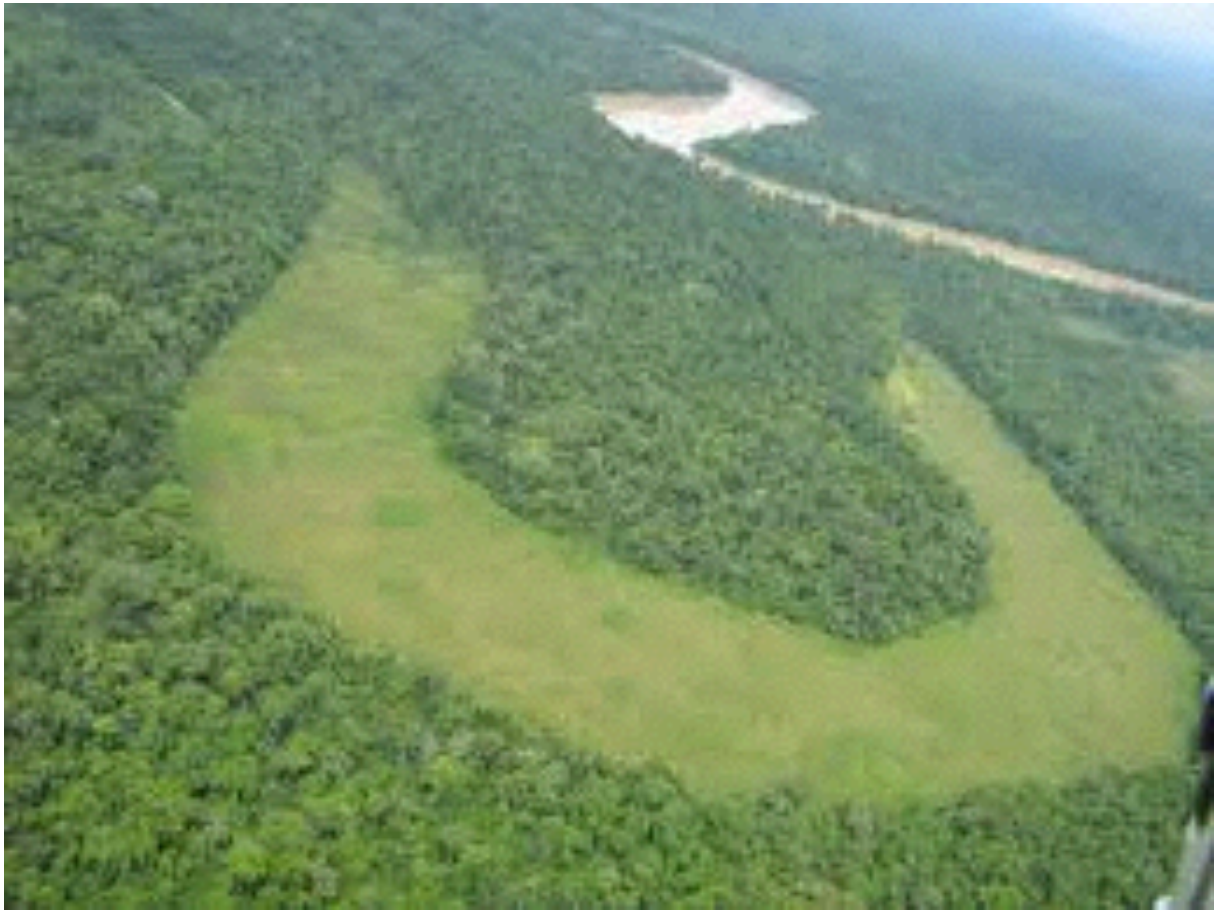

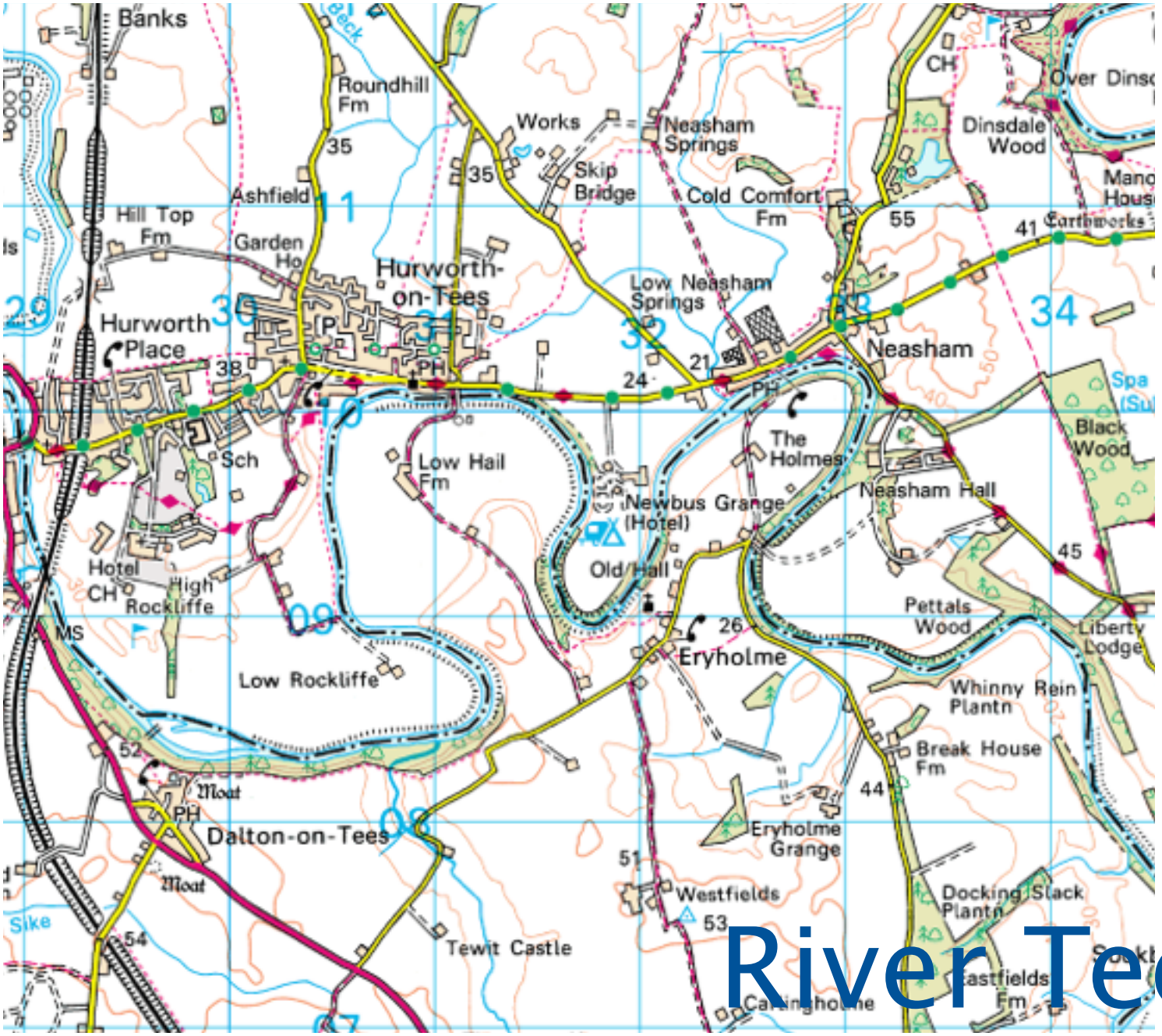
Banks
Roundhill Fm
Works
Neasham Springs
Skip Bridge
Cold Comfort Fm
CH
Over Dinsdale
Dinsdale Wood
Manor House
Earthworks
Ashfield
Hill Top Fm
Garden Ho
Hurworth-on-Tees
Low Neasham Springs
Hurworth Place
Neasham
Sch
Low Hail Fm
The Holmes
Black Wood
Newbus Grange (Hotel)
Neasham Hall
Hotel
CH
High Rockliffe
Old Hall
Pettals Wood
Liberty Lodge
Eryholme
Low Rockliffe
Whinny Rein Plantn
Break House Fm
Moat
Dalton-on-Tees
Eryholme Grange
Westfields
Docking Slack Plantn
Tewit Castle
Eastfields Fm
Carlingholme

River Tees

Questions

Study the OS map

1. Draw and label a cross section of the river at the church in Hurworth-on-tees.
2. Describe the course of the river and explain why it flows in this manner.
3. Which meander do you think will be cut off to form an oxbow lake first. Explain your answer.

How would you describe this landscape? (30 words)

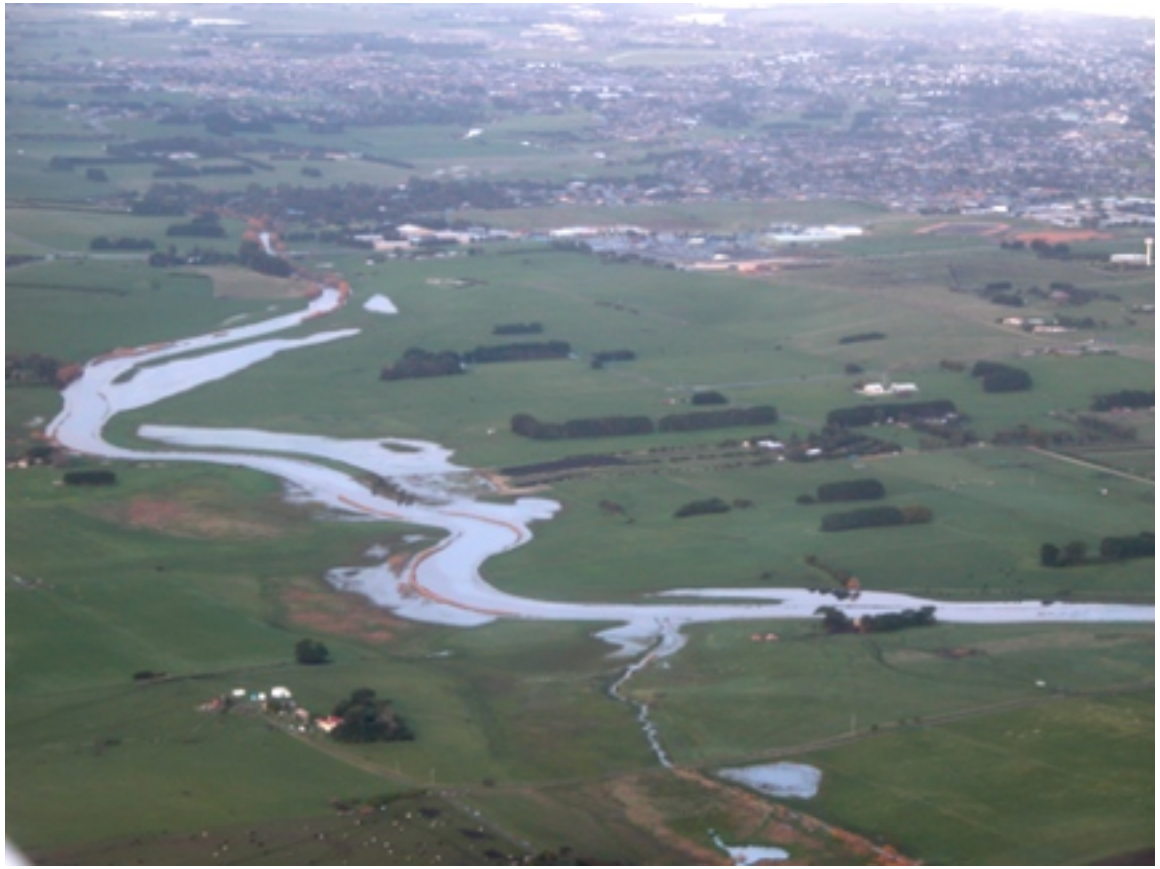

Floodplains

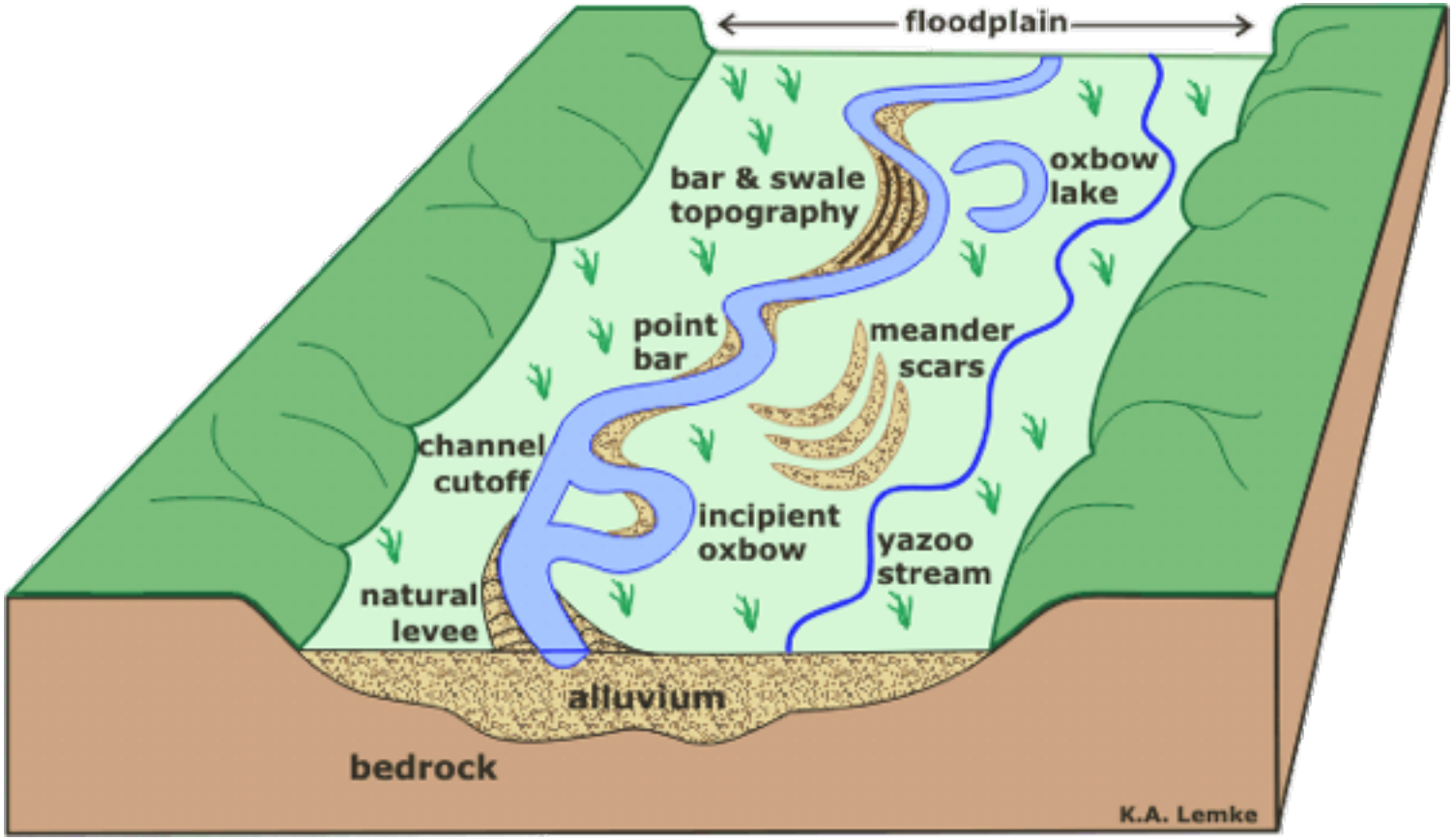

What will happen during a flood?

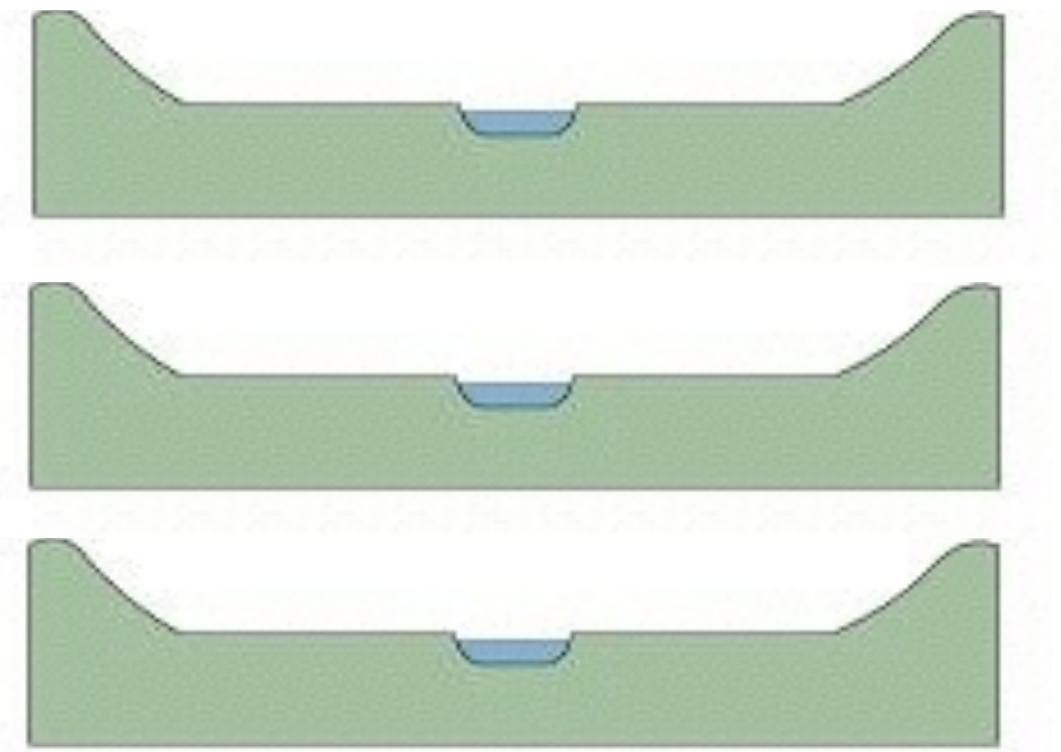

- Normal
- Flooding
- After several floods

(levee formation)

Over to you

- Using diagrams **explain** how levees are formed
- Include as much detail in your explanation as you can

Why is this important to us?

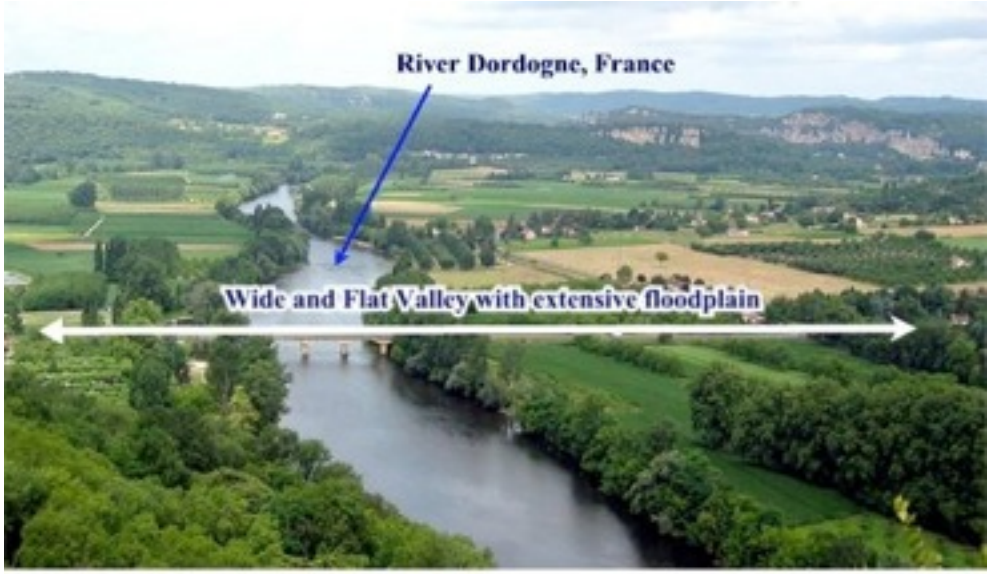

Photo Source: L Crisp - on www.geographyphotos.com

- What activity do you find a lot on flood plains?
- Why would they do this knowing that the land is liable to flooding?

Test your partner

- Write down 3 questions about this topic so far
- They can be as difficult as you want but you must be able to answer them yourself
- Ask your partner the questions, how many can they get right?